Molly Q States of Matter

Fill in the blank below each picture from the book to identify which state of matter, gas ,liquid or solid the water is shown in.

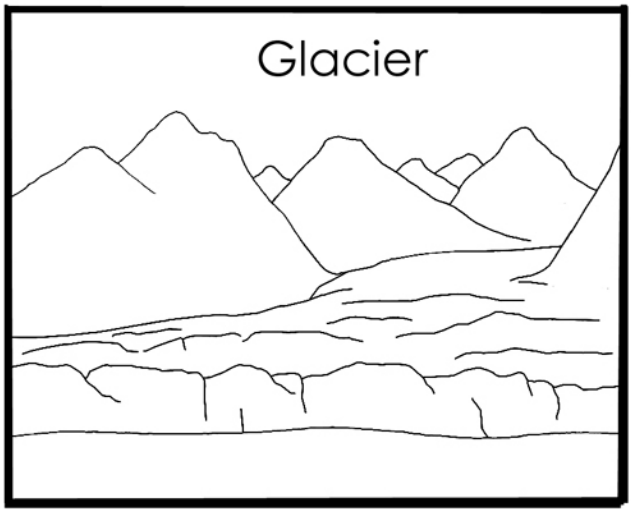

Water trapped in a glacier is in a _____ state.

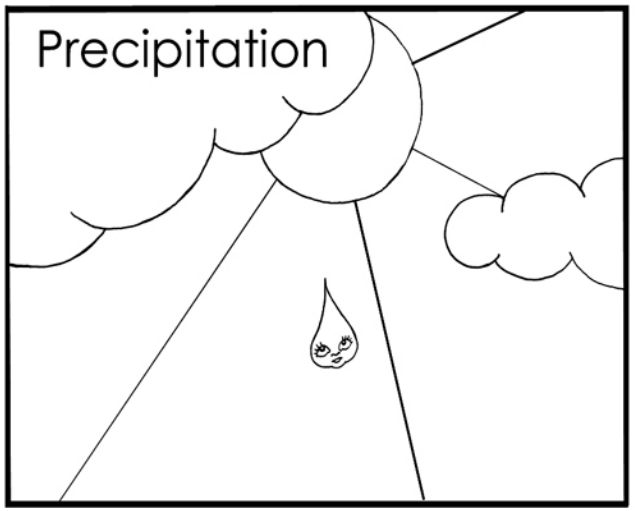

When precipitation falls as rain it is in a _____ state.

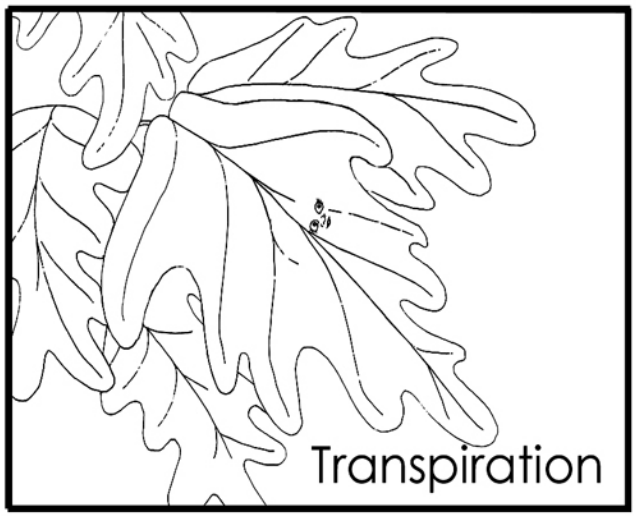

Water transpires through plants in a _____ state.

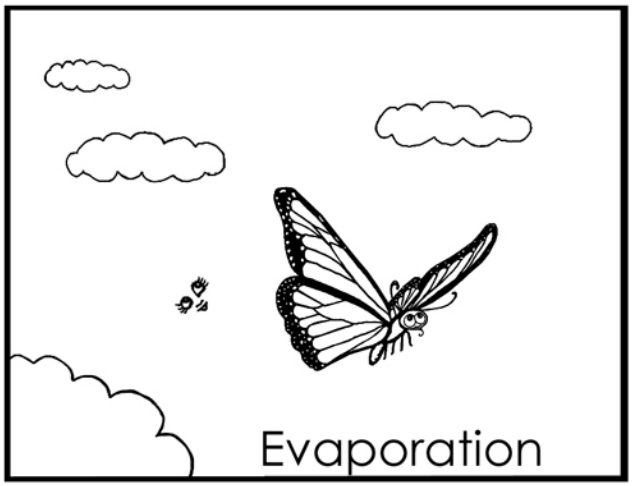

Water evaporates into the air in a _____ state.

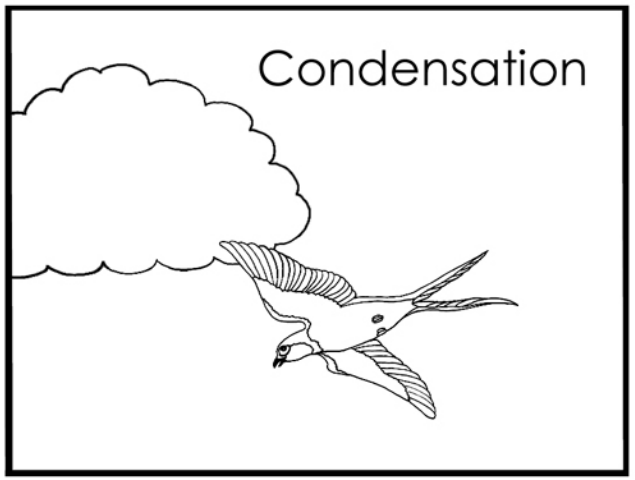

Water collects in clouds as it changes from a _____ state to a _____ state.

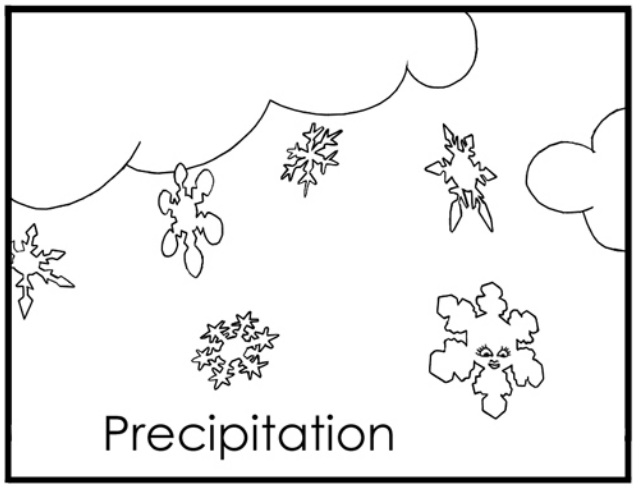

When precipitation falls as snow it is in a _____ state.

TEK 112.5 b7